COLÉGIO APLICATIVO

CONTANDO E REGISTRANDO

1-

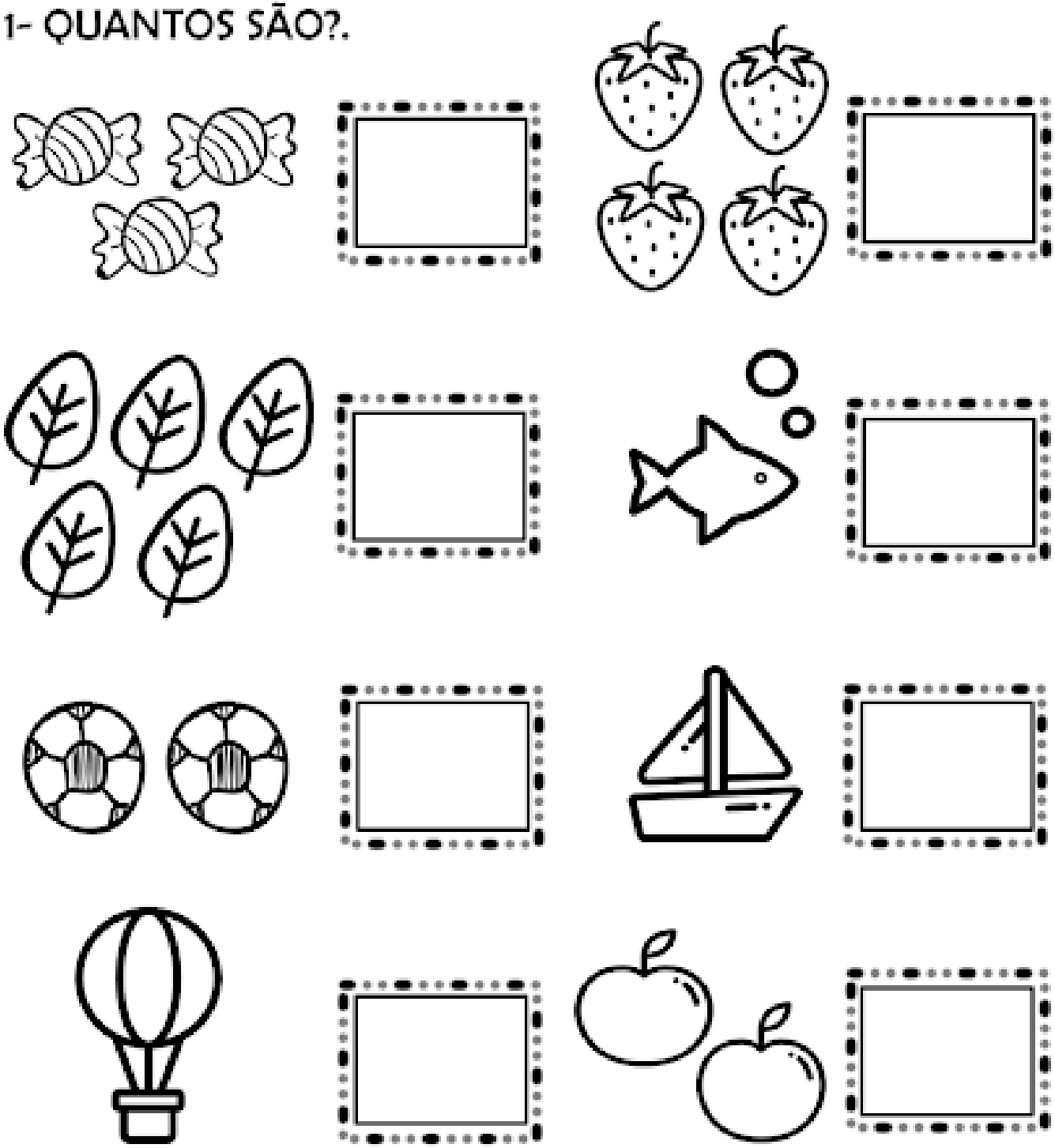

QUANTOS SÃO?.

NOME:_____ DATA: **24/03/2021**

JARDIM II - Prof.ª _____